Counting Dinosaurs

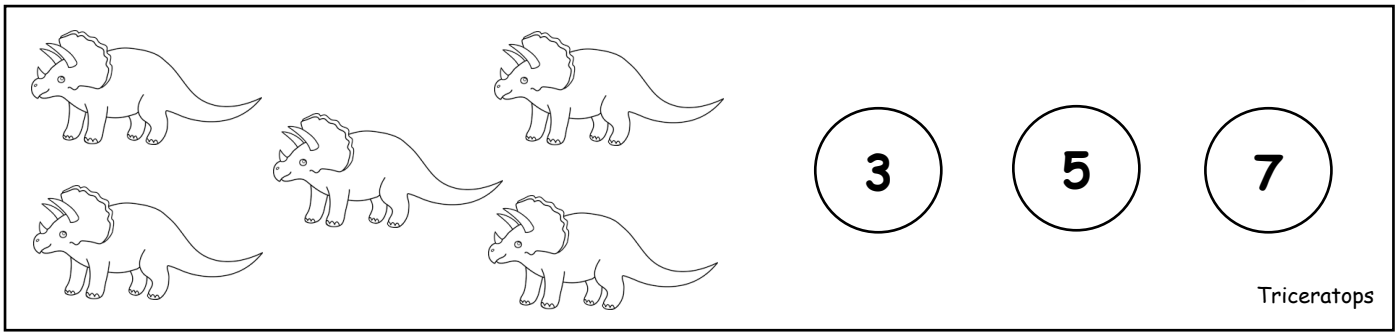

- Count the dinosaurs and colour in the correct number. Use the number line to help.

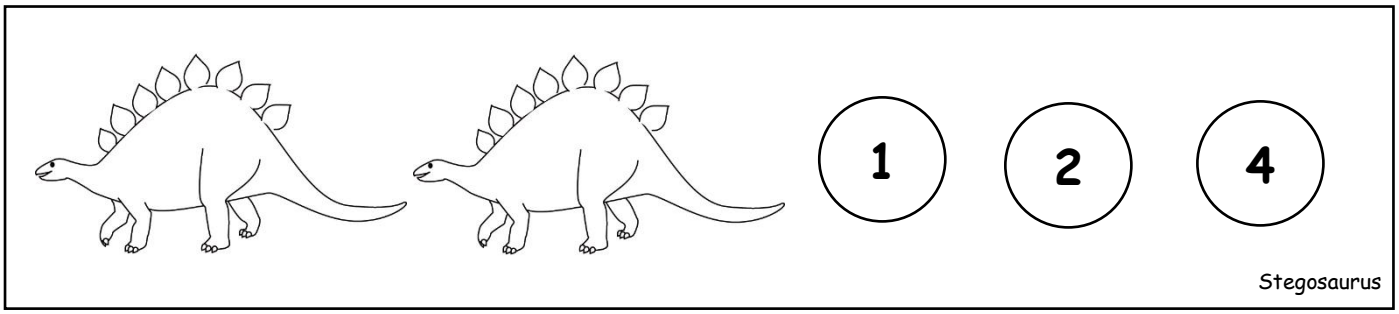

- Colour in the dinosaurs, take care to stay in the lines.

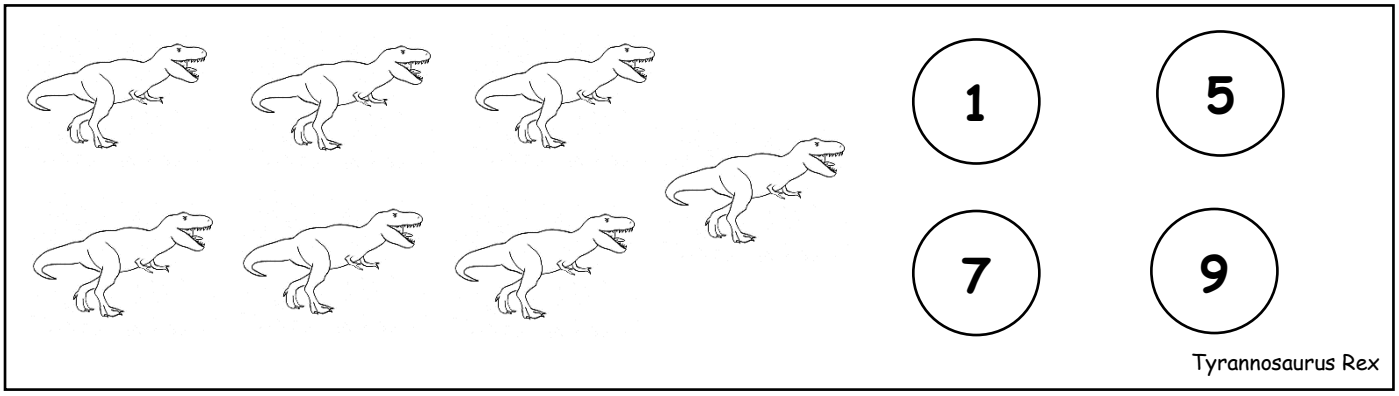

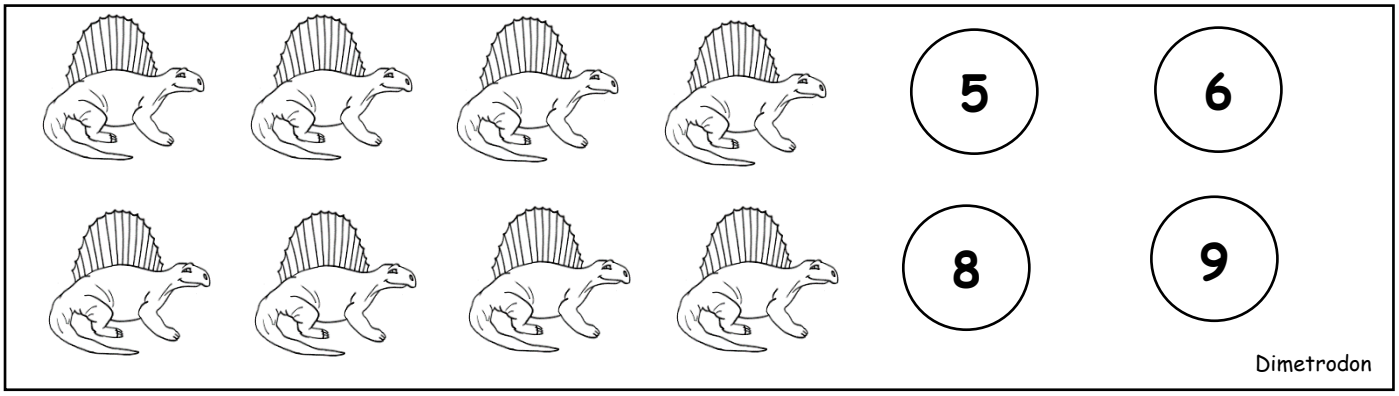

- Can you find out what the names of the dinosaurs are? Try saying their names, some of them are long and tricky but have a go.

1	2	3	4	5	6	7	8	9	10
one	two	three	four	five	six	seven	eight	nine	ten